Name _____

What is Area?

Area is the size of a surface. Use the grid as a reference, what are the areas of these shapes below? (1 ☐ = 1 unit^2.)

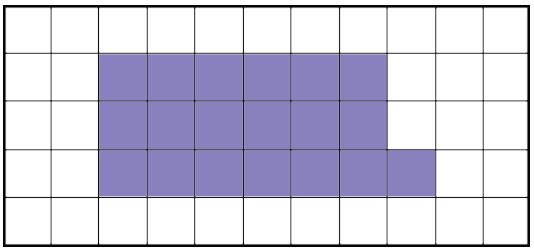

example: The area of this shape is 19 unit^2.

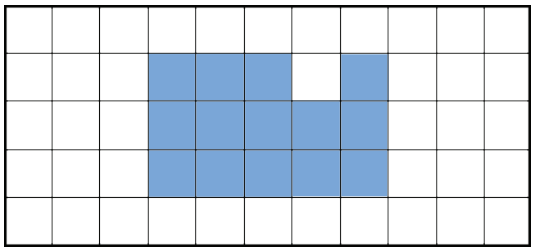

1.

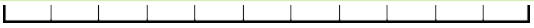

The area of this shape is _____ unit^2

PREVIEW
Please login or register to download the printable version of this worksheet.
www.allkidsnetwork.com

2.

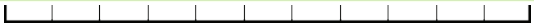

The area of this shape is _____ unit^2.

3.

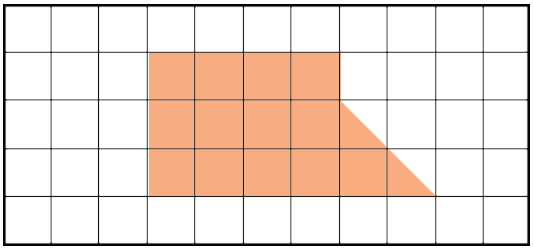

The area of this shape is _____ unit^2.

4.

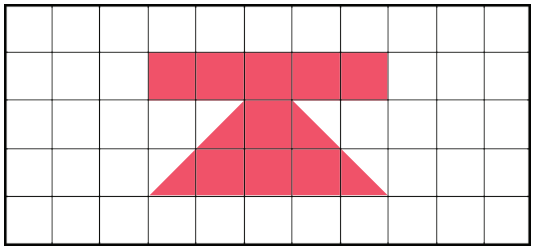

This area of this shape is _____ unit^2.

5. This area of this shape is _____ unit^2.

© Copyright AllKidsNetwork.com

Name _____

What is Area?

Area is the size of a surface. Use the grid as a reference, what are the areas of these shapes below? (1 □ = 1 unit^2.)

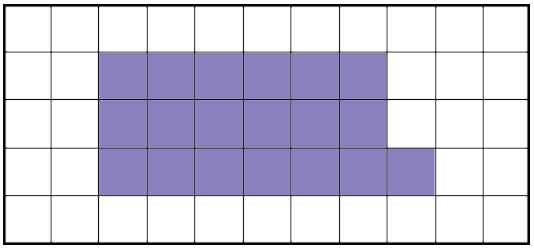

example: The area of this shape is 19 unit^2.

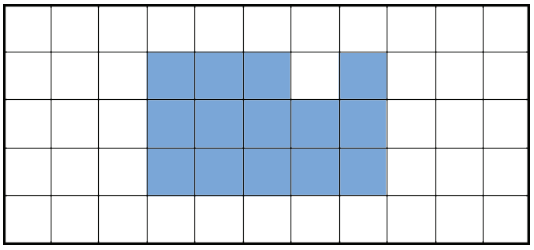

1.

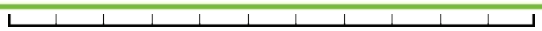

The area of this shape is 14 unit^2.

PREVIEW
Please login or register to download the printable version of this worksheet.
www.allkidsnetwork.com

2.

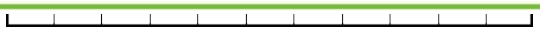

The area of this shape is 11 unit^2.

3.

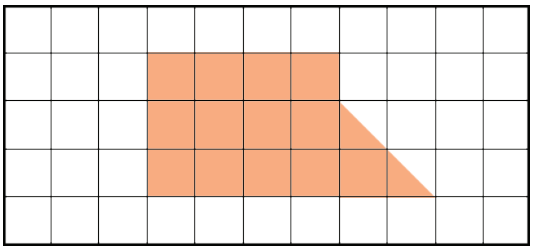

The area of this shape is 13 unit^2.

4.

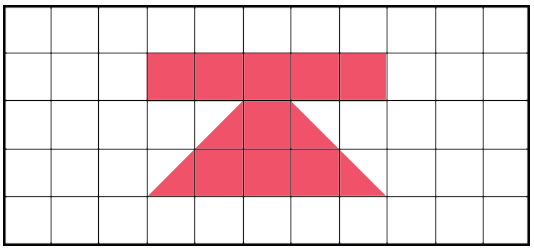

This area of this shape is 14 unit^2.

5. This area of this shape is 11 unit^2.

© Copyright AllKidsNetwork.com