Math

Name _____

Comparison Worksheet

Most and Least

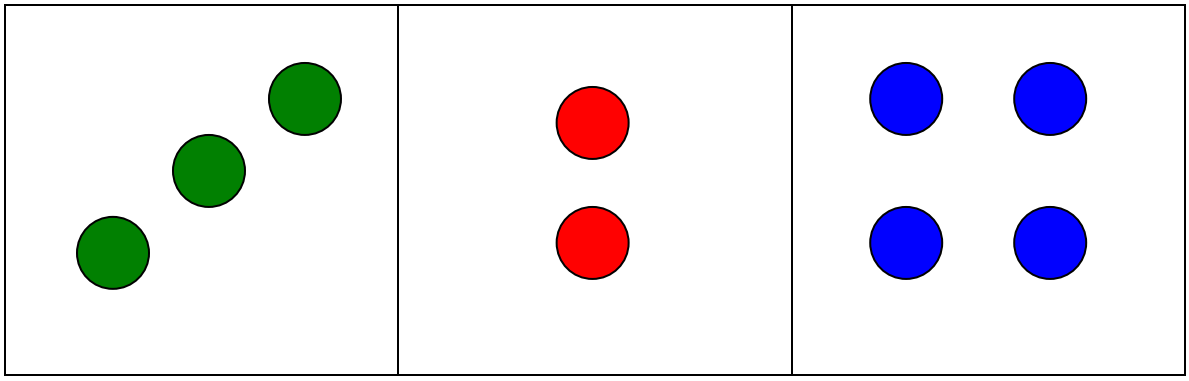

Circle the box that has the **most** circles.

PREVIEW
Please login or register to download the printable version of this worksheet.
www.allkidsnetwork.com

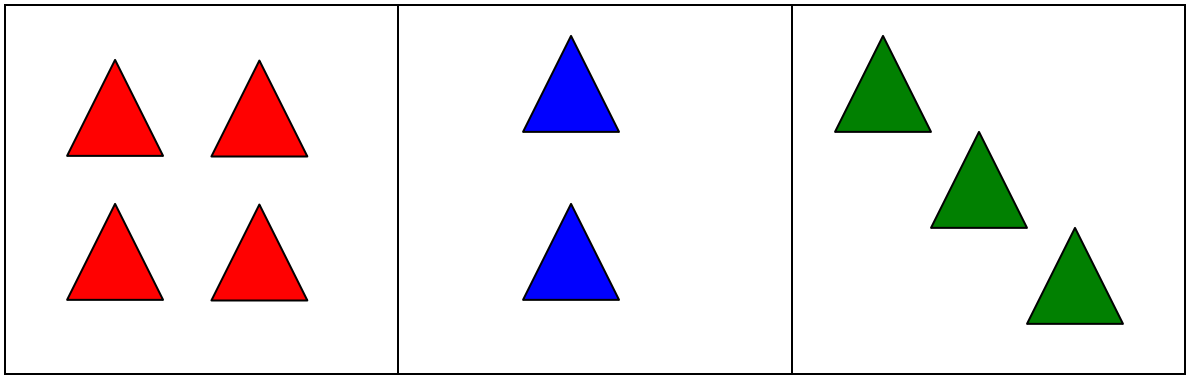

Circle the box that has the **most** triangles.