Math

Name _____

Comparison Worksheet

Most and Least

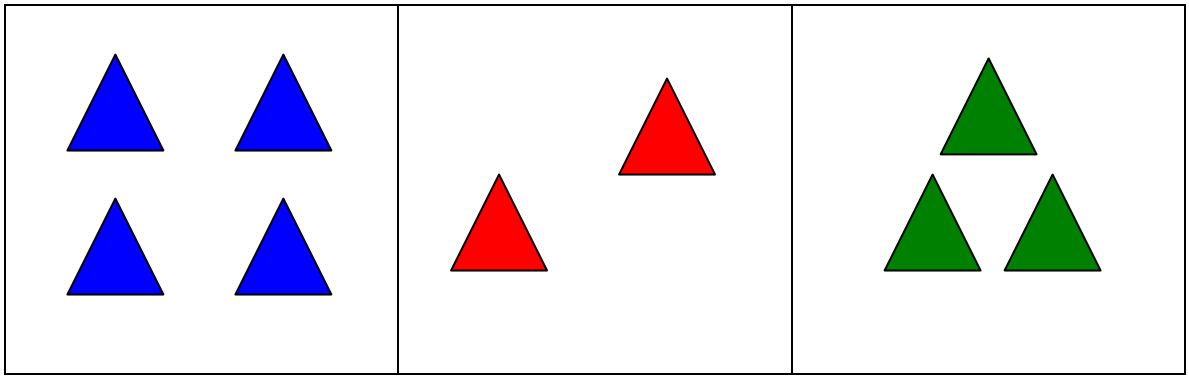

Circle the triangles in the box that has the **least** triangles.

PREVIEW
Please login or register to download the printable version of this worksheet.
www.allkidsnetwork.com

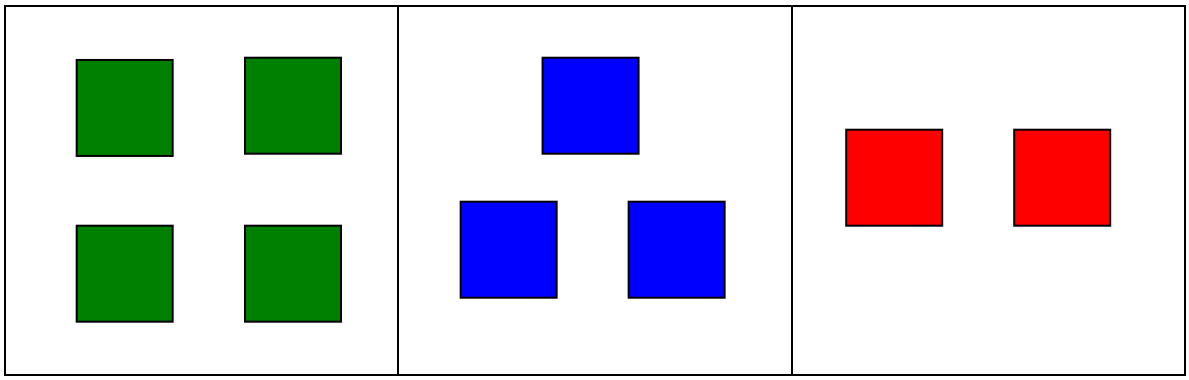

Circle the squares in the box that has the **least** squares.