Name _____

Fraction, Decimal, Percentage

Look carefully at the given models and complete the table below. The first one has been done as an example.

Model	Fraction	Decimal	Percentage
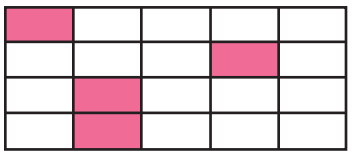	$\frac{4}{20} = \frac{2}{10}$	0.2	20%
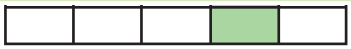			
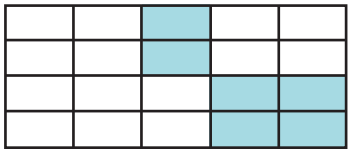			
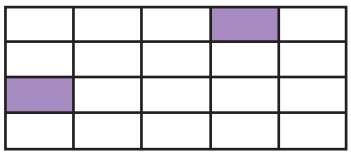			

PREVIEW
Please login or register to download the printable version of this worksheet.
www.allkidsnetwork.com

© Copyright AllKidsNetwork.com

Name _____

Fraction, Decimal, Percentage

Look carefully at the given models and complete the table below. The first one has been done as an example.

Model	Fraction	Decimal	Percentage
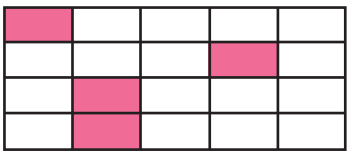	$\frac{4}{20} = \frac{2}{10}$	0.2	20%
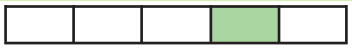	20 10		
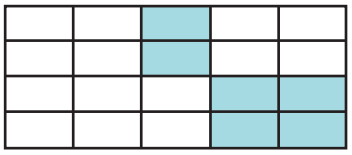	$\frac{6}{20} = \frac{3}{10}$	0.3	30%
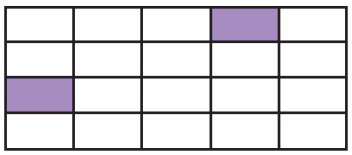	$\frac{2}{20} = \frac{1}{10}$	0.1	10%

PREVIEW
Please login or register to download the printable version of this worksheet.
www.allkidsnetwork.com

© Copyright AllKidsNetwork.com