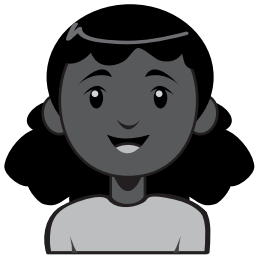

Name _____

Caterpillar Math

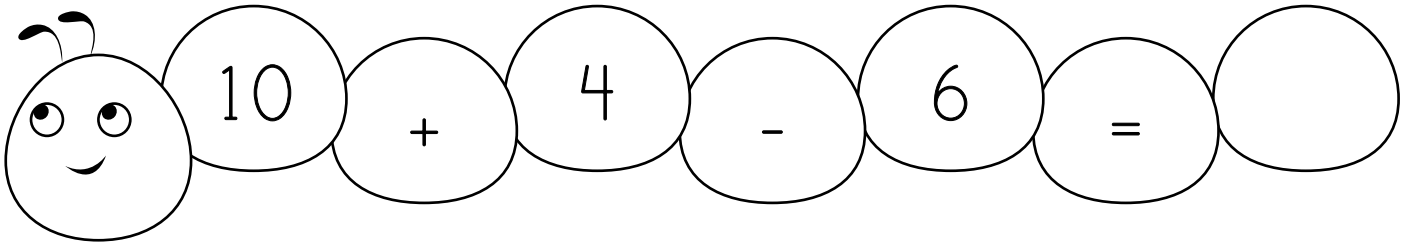

Solve the equations below.

PREVIEW
Please login or register to download the printable version of this worksheet.
www.allkidsnetwork.com

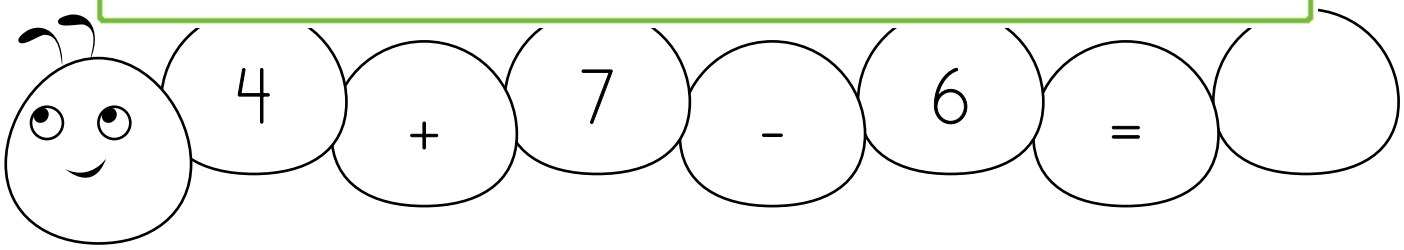

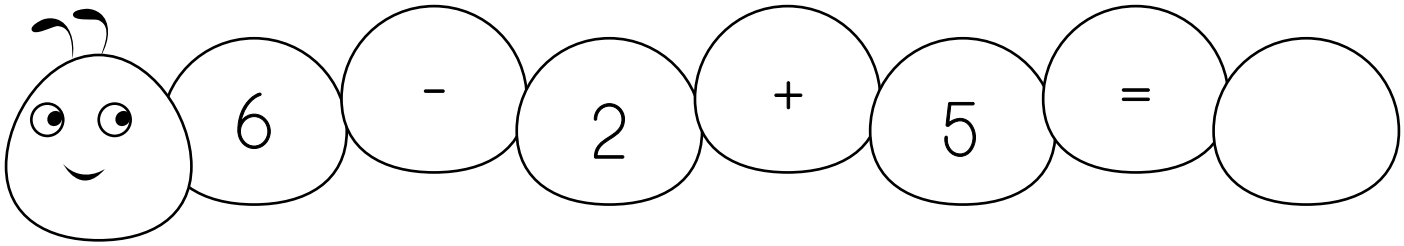

© Copyright AllKidsNetwork.com