Name _____

Line of Symmetry

Some symmetric shapes have more than one line of symmetry. Look carefully at the shapes below, count and write down how many lines of symmetry they have.

example:

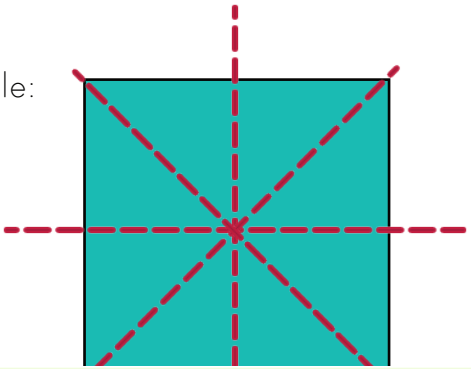

A square has 4 lines of symmetry.

PREVIEW
Please login or register to download the printable version of this worksheet.
www.allkidsnetwork.com

1. A rectangle has ____ lines of symmetry.

2. A regular hexagon has ____ lines of symmetry.

3.

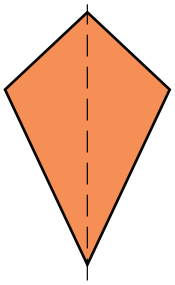

A regular triangle has ____ lines of symmetry.

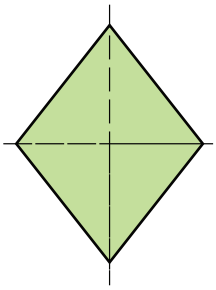

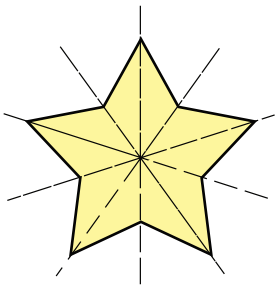

4. A kite shape has ____ lines of symmetry.

5. A rhombus has ____ lines of symmetry.

6. A regular star shape has ____ lines of symmetry.

© Copyright AllKidsNetwork.com

Name _____

Line of Symmetry

Some symmetric shapes have more than one line of symmetry. Look carefully at the shapes below, count and write down how many lines of symmetry they have.

example:

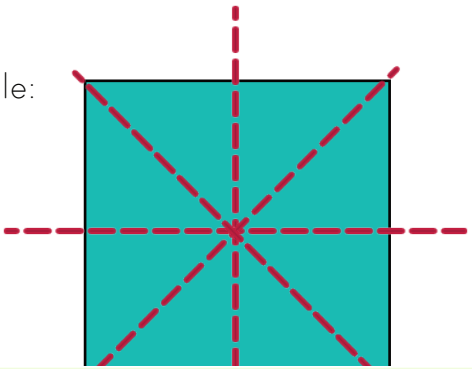

A square has 4 lines of symmetry.

PREVIEW
Please login or register to download the printable version of this worksheet.
www.allkidsnetwork.com

1.

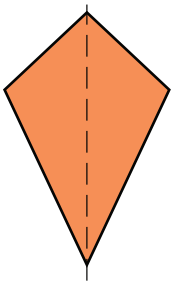

A rectangle has 2 lines of symmetry.

2.

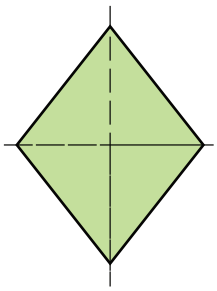

A regular hexagon has 6 lines of symmetry.

3.

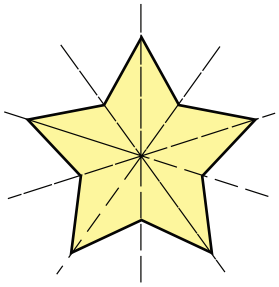

A regular triangle has 3 lines of symmetry.

4. A kite shape has 1 lines of symmetry.

5. A rhombus has 2 lines of symmetry.

6. A regular star shape has 5 lines of symmetry.

© Copyright AllKidsNetwork.com